translations mystery picture

1.

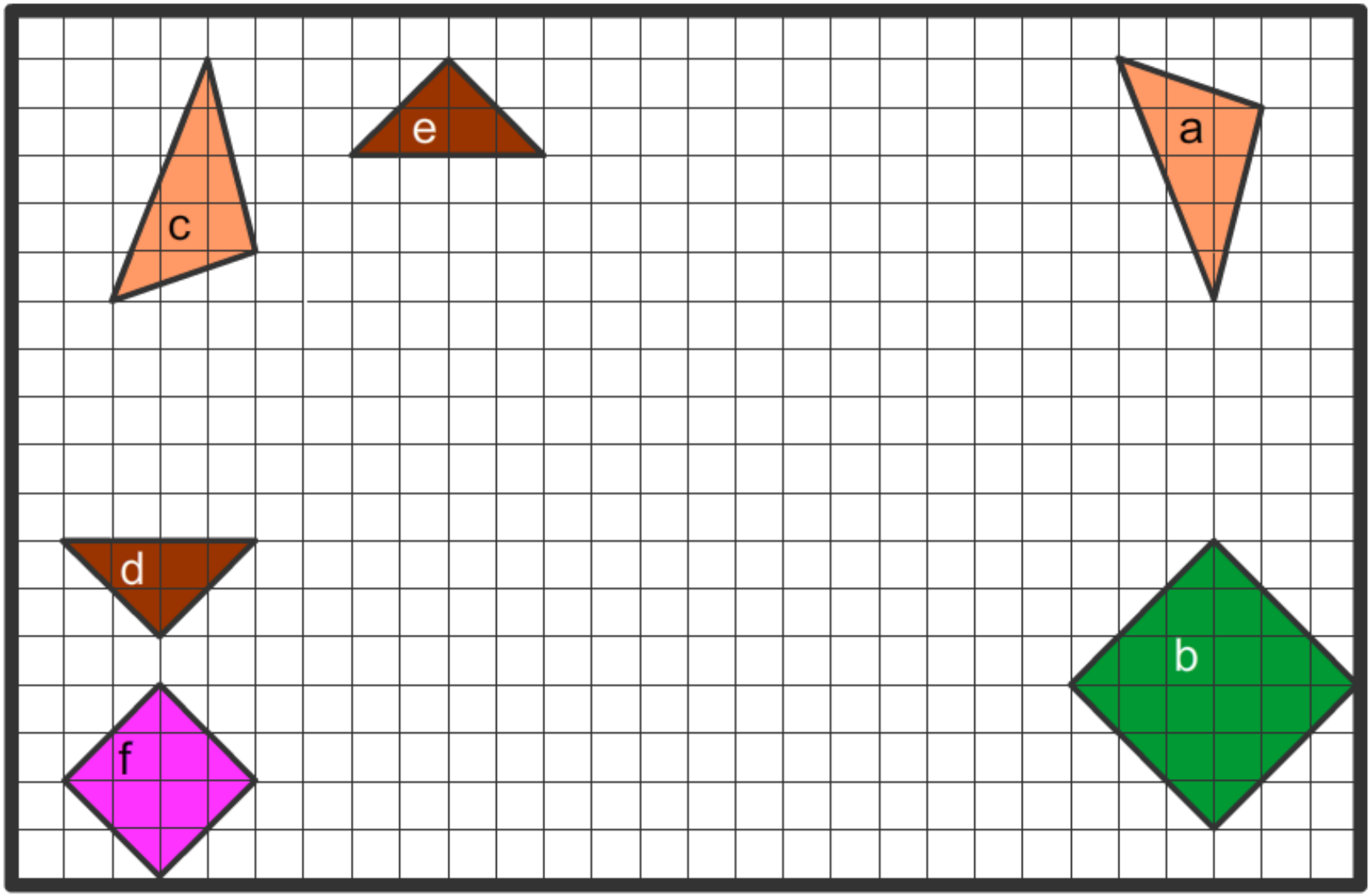

Translate shape **a** 10 units left and 3 units down.

2. Translate shape **b** 12 units left and 4 units up.

3. Translate shape **c** 11 units right and 10 units down.

4. Translate shape **d** 6 units right.

5. Translate shape **e** 6 units down.

6. Translate shape **f** 15 units right and 6 units up.

answer

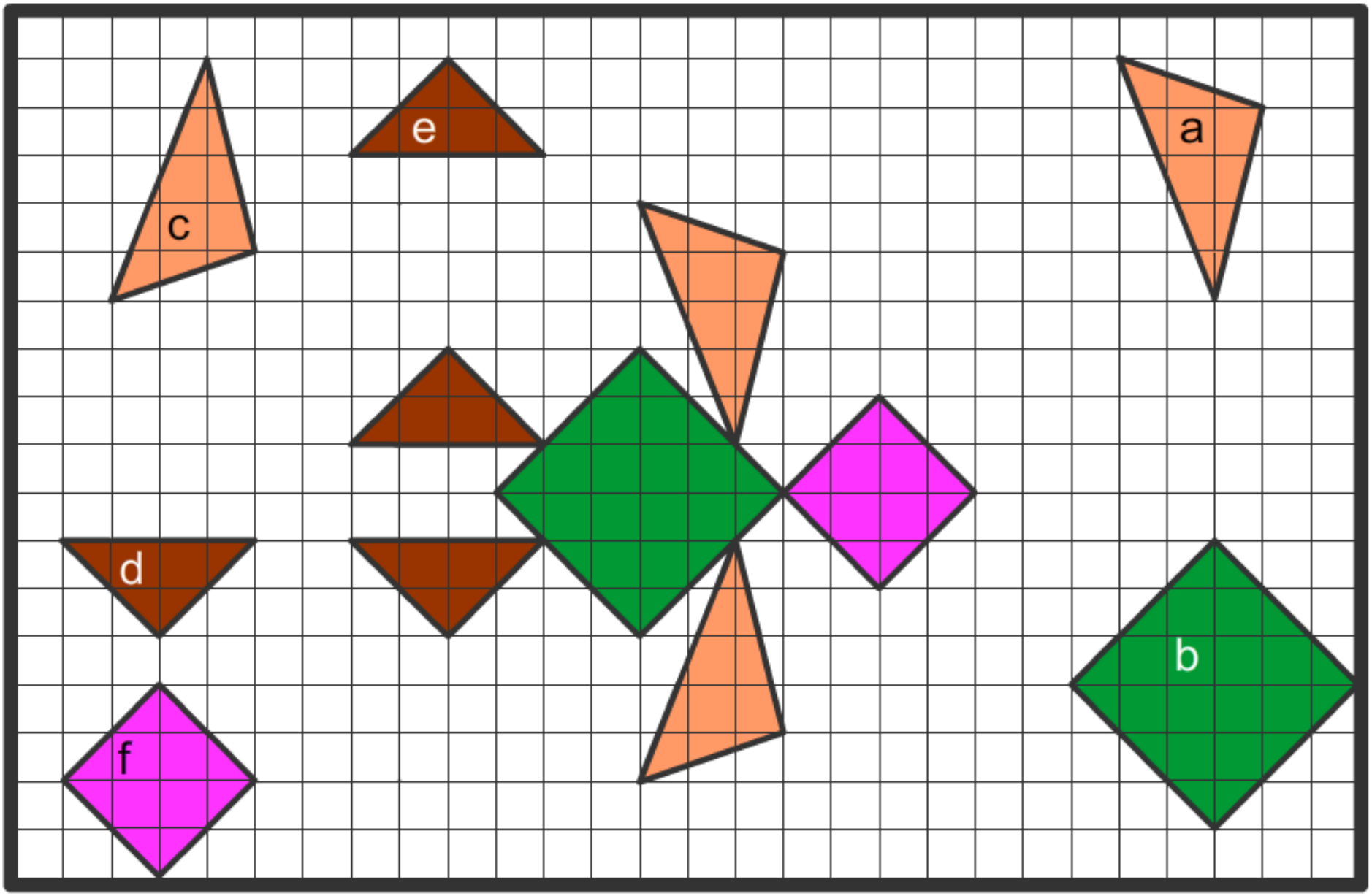

© Nicola Waddilove www.MathsPad.co.uk

Want More?

Please visit my TpT Store

www.teacherspayteachers.com/Store/Nicola-Waddilove

for more free and priced resources

you might also like:

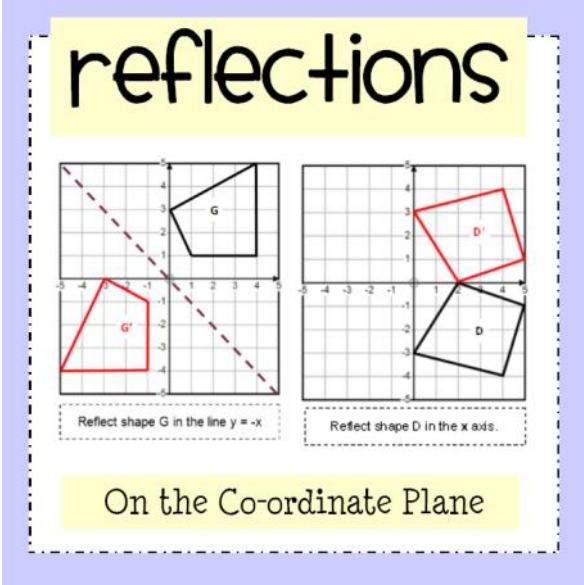

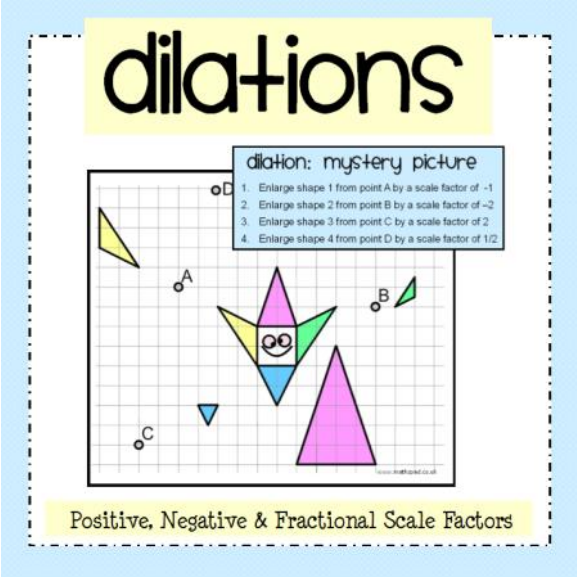

get in touch!

Questions or requests?

Please email me:

nicolawaddilove@gmail.com

Also don't forget to follow me on TpT to receive updates!

Terms of Use

© Nicola Waddilove. Your download includes a limited licence for personal classroom use only.
This licence is not transferable to another teacher.
This resource is not to be uploaded to the internet or local network in any form.
It is not to be listed as a product for sale or for free by another individual.

Thank you for respecting my time and work!

Nicola